Chapter 14 Quiz 01

Determine the number of non-equivalent carbons and label each set (a,b,c, etc.) in the compounds below.

1.

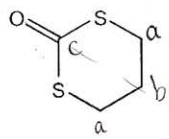

internal symmetry

2.

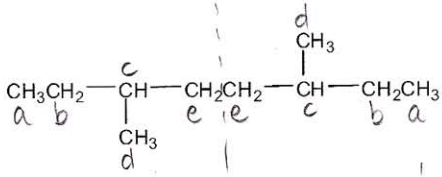

3.

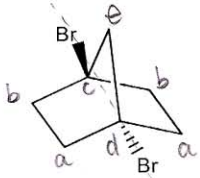

top

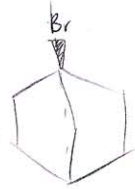

4.

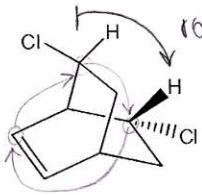

rotated

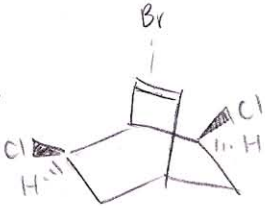

TOP

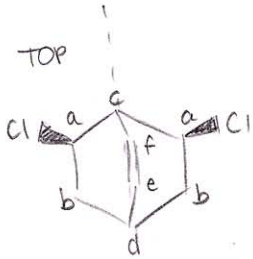

5.

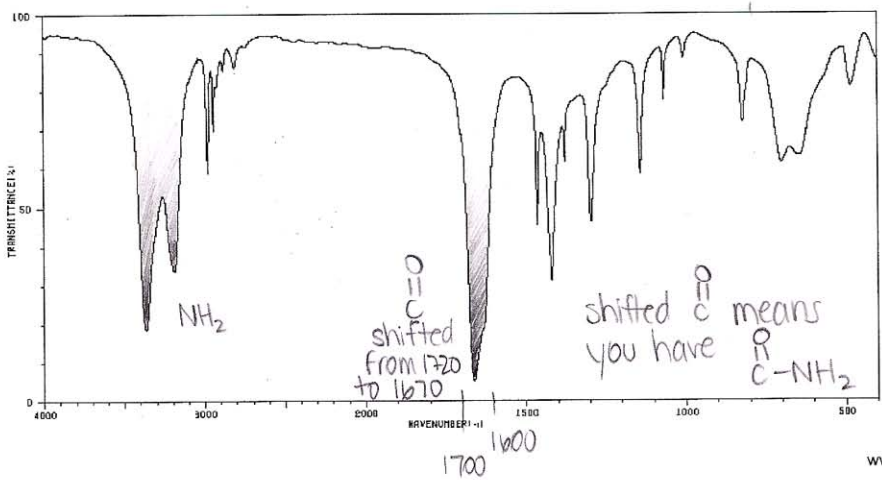