Chapter 17 Worksheet 02

Reactions: Please provide the major product or the reagents for the reactions below.

1.

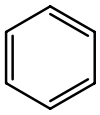

1. $CO/HCl/AlCl_3/CuCl$
2. H_2SO_4, HNO_3 →
3. Zn(Hg), aq. HCl
4. NaOH

2.

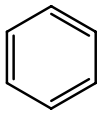

1. $Cl\text{-}C(CH_3)_3$ / $AlCl_3$
2. Cl_2, $FeCl_3$ →
3. (2)NaOH, 350°C
4. H^+

2.

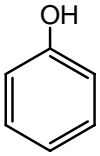

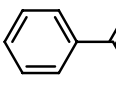

1. , $AlCl_3$ →
2. Fuming H_2SO_4

4.

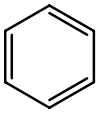

1. HNO_3, H_2SO_4
2. Sn, aq. HCl →
3. NaOH
4. $CH_3(CH_2)_2Cl$, $AlCl_3$

5.

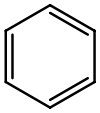

1. Br_2, $FeBr_3$
2. (2)NaOH, 350°C →
3. $Br\text{-}CH_2CH_2CH_3$

6.

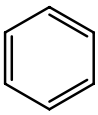

1. Br_2, $FeCl_3$ →
2. $NaNH_2/NH_3$

7.

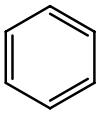

1. CH_3CH_2Cl, $AlCl_3$
2. NBS, hv →
3. NaCN, acetone

8.

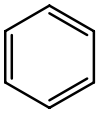

1. Br_2, $FeBr_3$
2. Mg, Et_2O →
3. 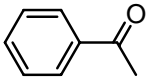

4. H_3O^+

9.

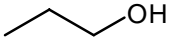

1. $Na_2Cr_2O_7$, H_2SO_4, H_2O
2. $SOCl_2$ →
3. 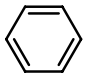 , $AlCl_3$
4. Zn(Hg), aq. HCl

10.

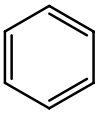

1. $CH_3CH_2\overset{O}{\overset{\|}{C}}\text{-}Cl$, $AlCl_3$
2. HNO_3, H_2SO_4 →
3. Zn(Hg), aq. HCl

11.

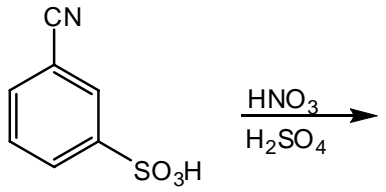

12.

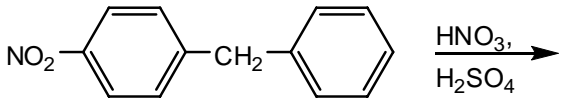

13.

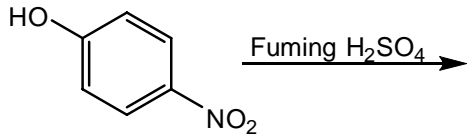

14.

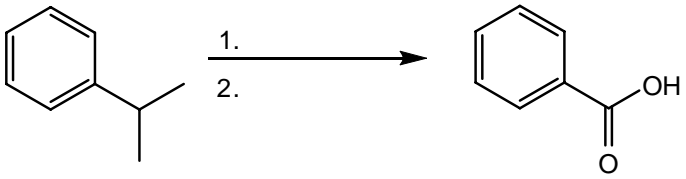

15.

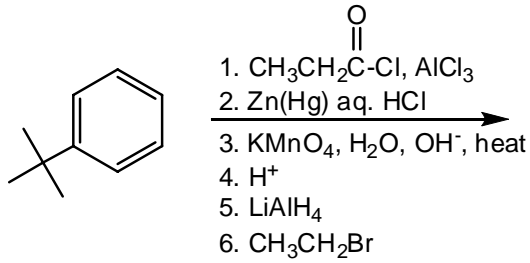

16.

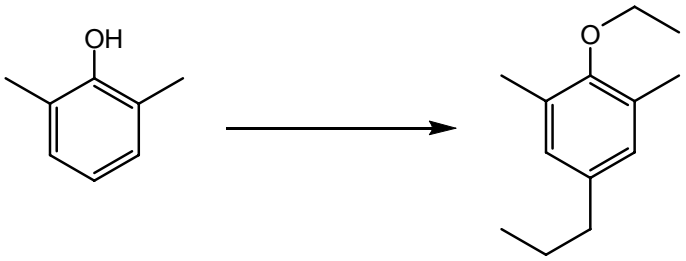

17.

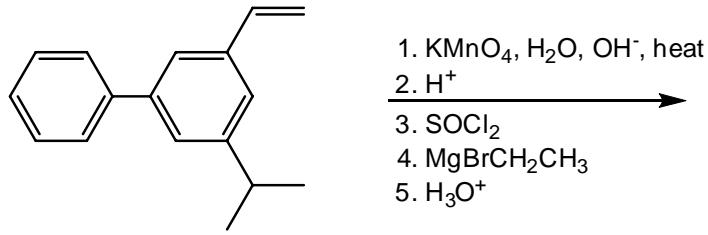

18.

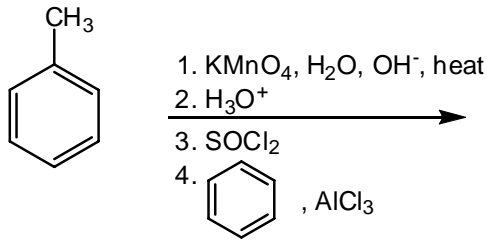

19.

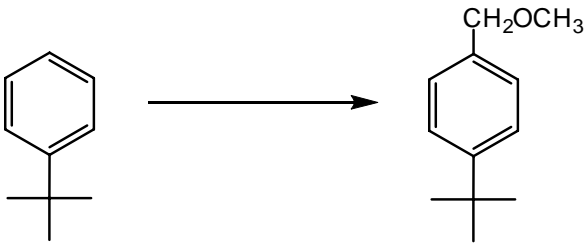

20.

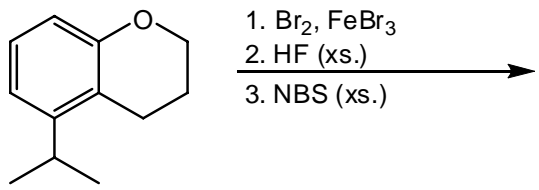
O
1. Br_2, $FeBr_3$
2. HF (xs.)
3. NBS (xs.)

21.

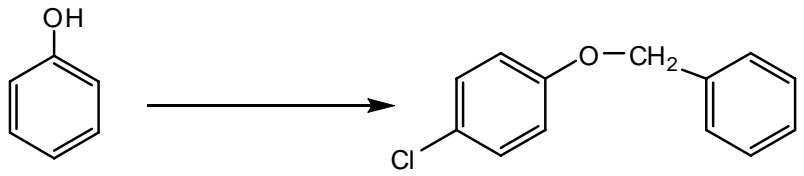
OH
O—CH_2
Cl

22.

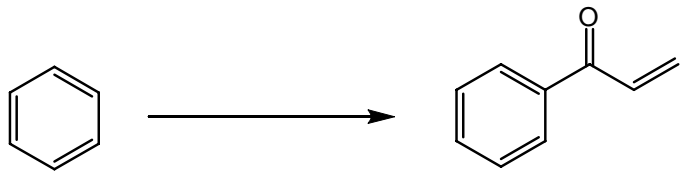
O

23.

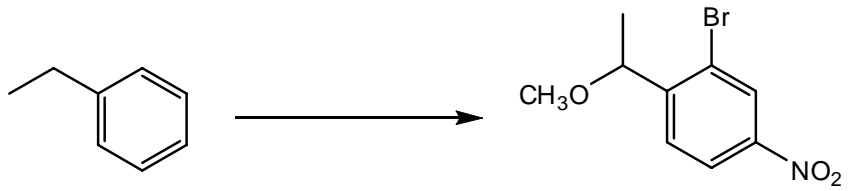
Br
CH_3O
NO_2

24.

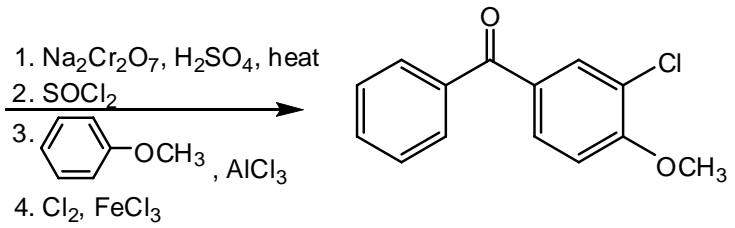
1. $Na_2Cr_2O_7$, H_2SO_4, heat
2. $SOCl_2$
3. OCH_3 , $AlCl_3$
4. Cl_2, $FeCl_3$
O
Cl
OCH_3

25.

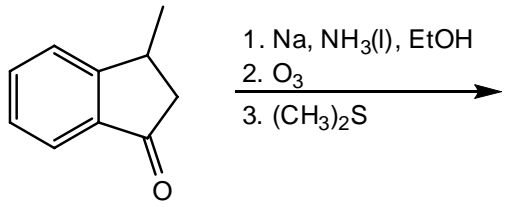

26.

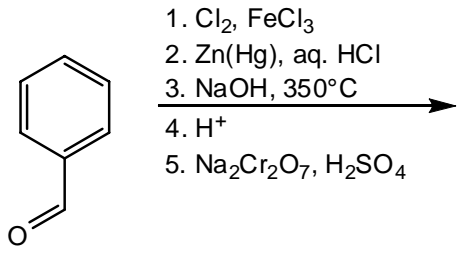

27.

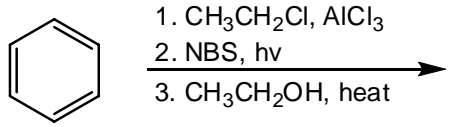

28.

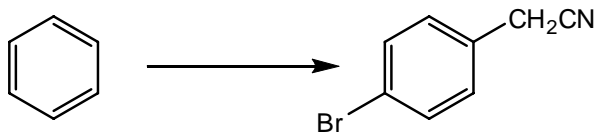

29.

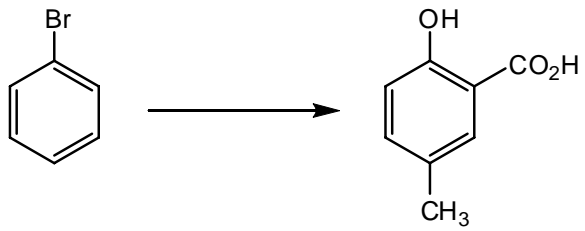

30.

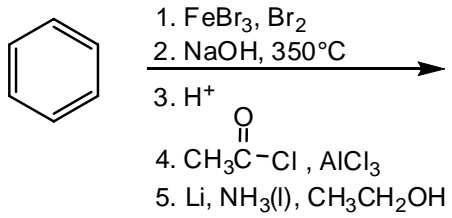

31.

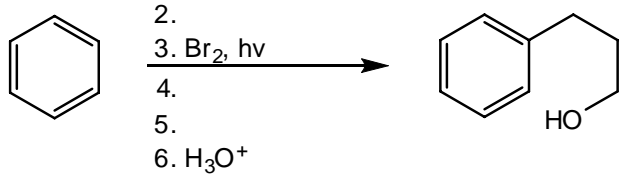

Synthesis: Synthesize the molecule below using any of the following reagents: benzene, any **stable, three carbon** molecule, any inorganic reagents, any oxidizing or reducing agents, and any peroxyacids.

32.

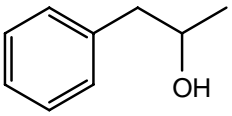

33.

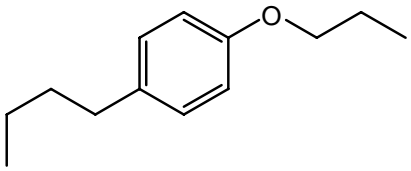

34.

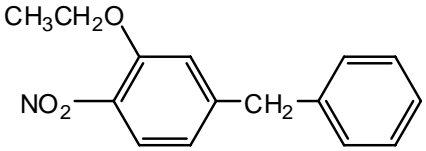

35.

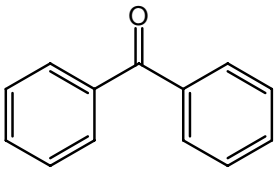

36.

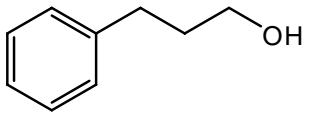

37.

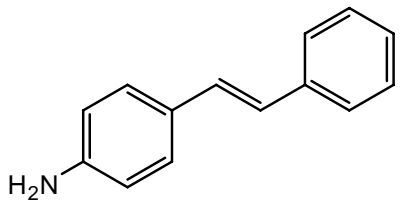

38.

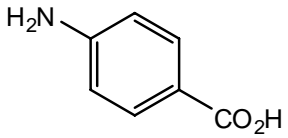

39.

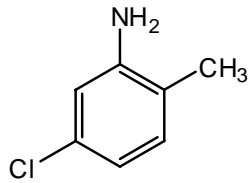

40.

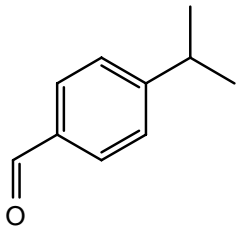

41.

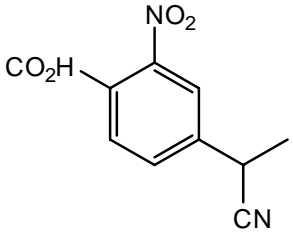

42.

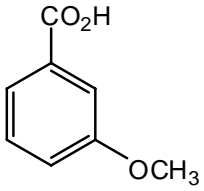

43.

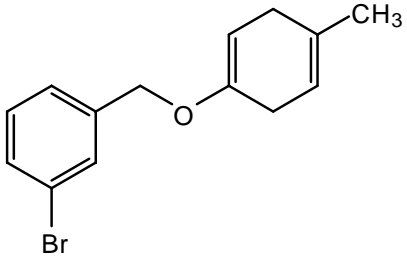